Homework

Name: _____

Remember that if you get stuck, you can go onto the relevant exercises on www.achildsguideto.com → Maths.

1.

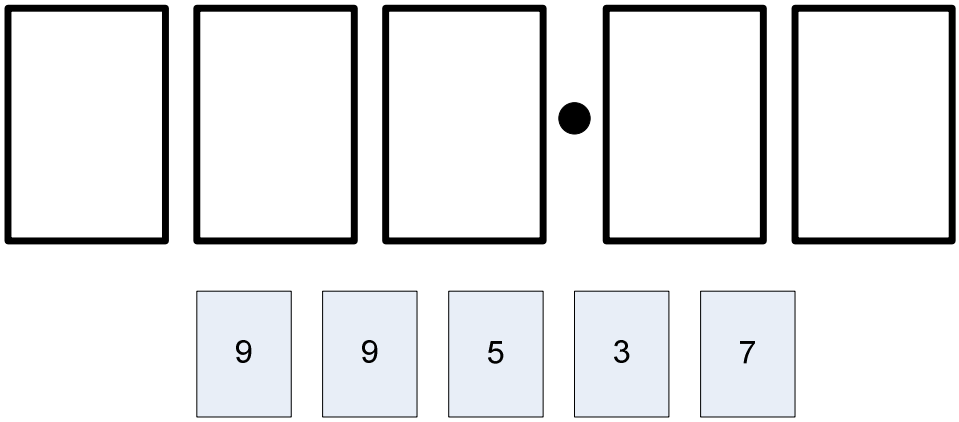

Choose which box to put each digit in to make the closest number to **700** that you can make. You must use all the digits. You can only use each digit the number of times it appears on the cards at the bottom.

2.

Round the following to the nearest...

Number	Nearest whole	Nearest 10	Nearest 100	Nearest 1000
352.7				
9927.1				

3.

Partition 162.84

4.

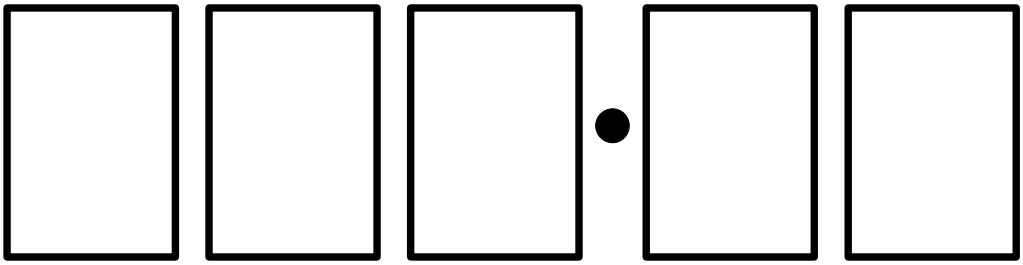

Choose which box to put each digit in to make the closest number to **800** that you can make. You must use all the digits. You can only use each digit the number of times it appears on the cards at the bottom.

9	6	5	1	7

5.

Write four hundred and two point seven in figures

6.

Write 603.96 in words

7.

Draw a line pairing up the numbers that add up to make 1000.

23	487
513	597
649	977
328	461
	672
	351

8.

Smallest

Largest

17 7.1 71.0 170

7.10 1.7

9.

Write 7065.4 in words

10.

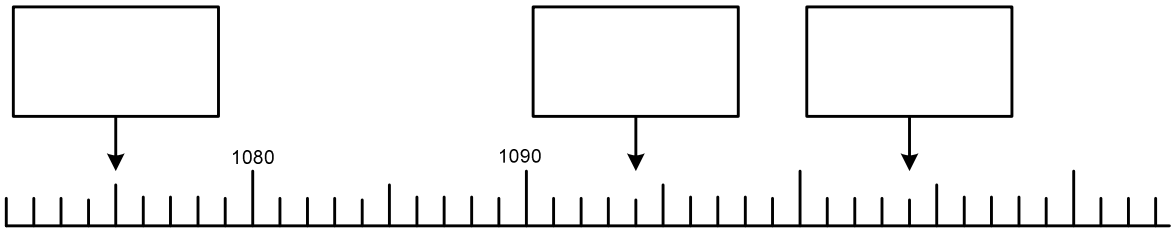

Write the numbers, as decimals, indicated by the arrows.